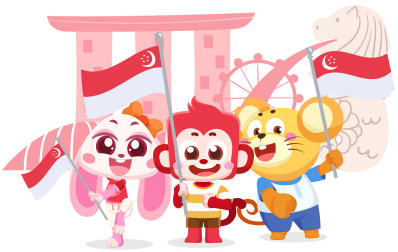

Kindergarten 2

Singapore National Day Worksheet

For the answer key, go to
blog. sparkedu.com/singapore-national-day-worsheets.sg

Spark Math

1

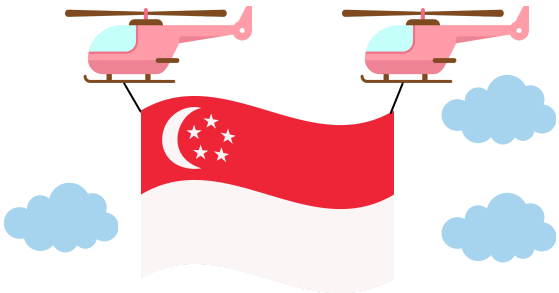

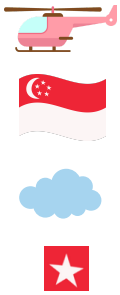

Count the items. How many of each?

: _____

: _____

: _____

: _____

2

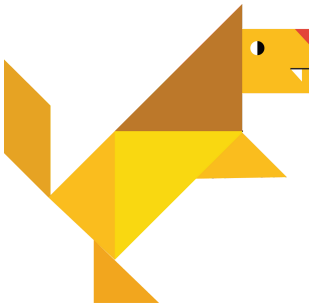

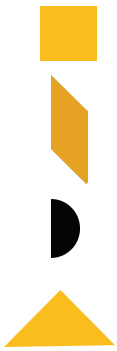

Count the number of shapes you can find in the picture.

: _____

: _____

: _____

: _____

3

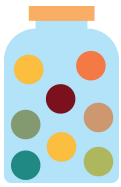

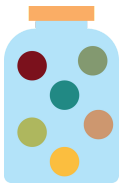

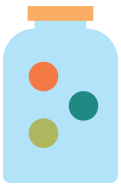

Circle pairs of marbles.
Is there an even number or an odd number?

ODD ☐
EVEN ☐

ODD ☐
EVEN ☐

ODD ☐
EVEN ☐

4

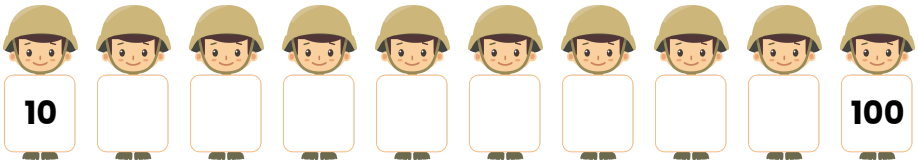

Skip counting by 10s. Fill in the missing numbers.

5

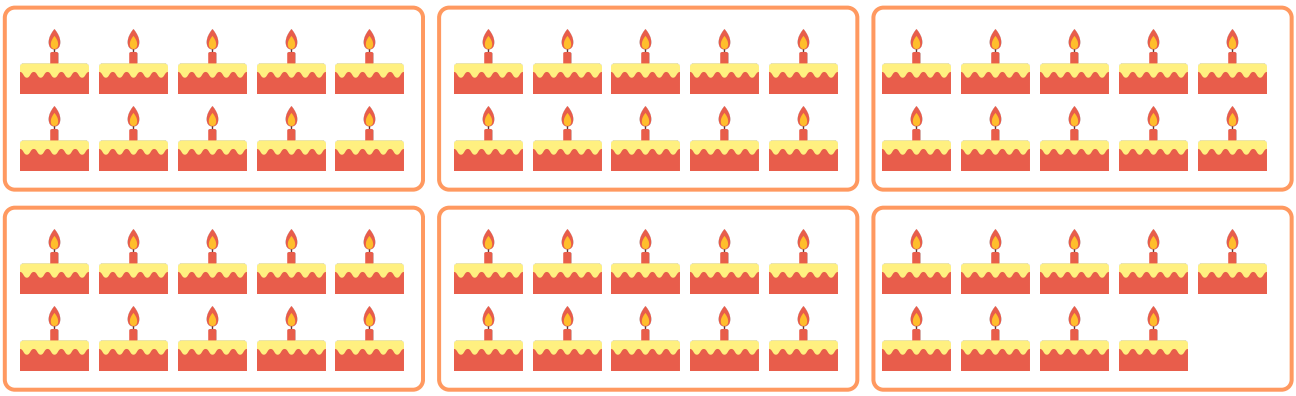

Count the number of cakes. Write the numbers.

59
fifty-nine

Tens	Ones

6

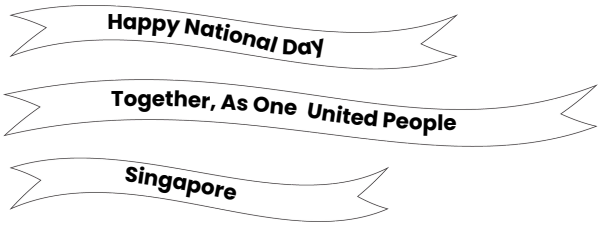

Circle the shortest ribbon.
Color the longest ribbon.

7

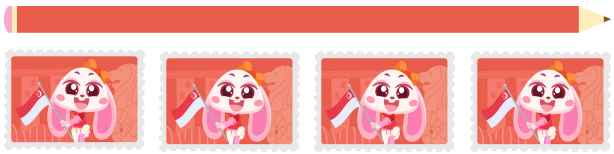

Fill in the blank.

The pencil is about _____ 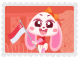 long.

8

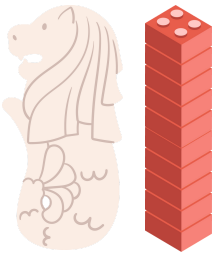

Fill in the blank.

The Merlion is about _____ 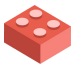 tall.

Scan for a FREE math test & report

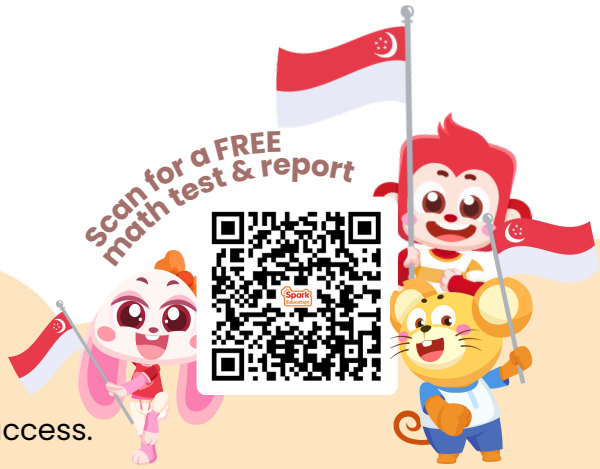