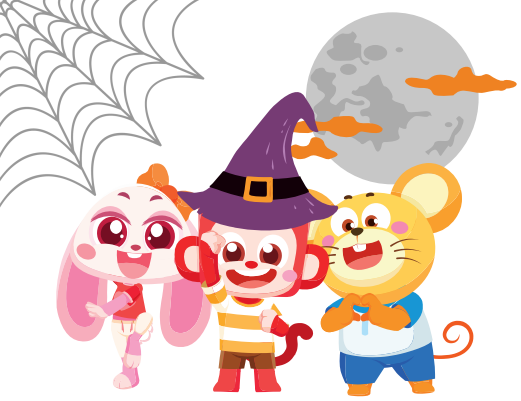

Kindergarten
Halloween Worksheet

For the answer key, go to
blog.sparkedu.com/halloween-worksheets

Spark Math

1

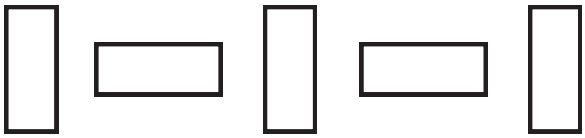

Draw the next shape to complete the pattern.

_____

2

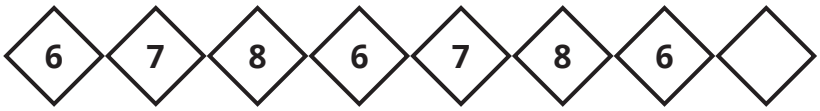

Complete the number pattern.

3

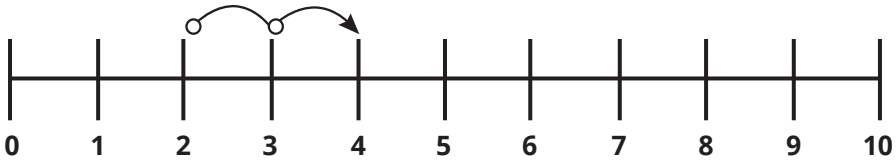

Count on. Write the correct answers.

2 more than 2 is _____

2 + 2 = _____

4

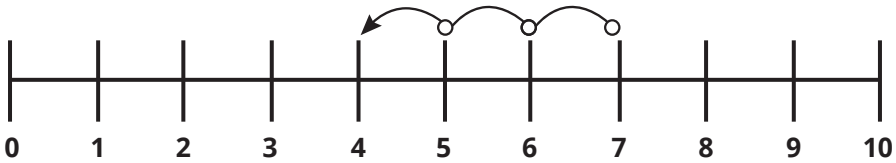

Count back. Write the correct answers.

3 less than 7 is _____

7 – 3 = _____

5 There are 10 cookies on each plate.
How many cookies are there altogether?
Count and write the answer in each box.

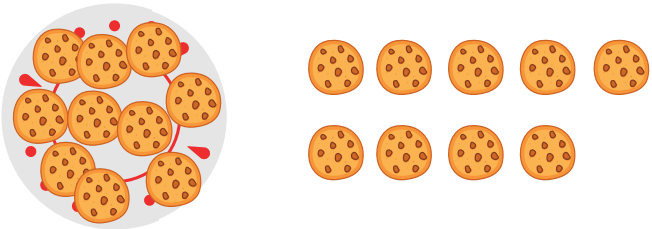

☐ + ☐ = ☐

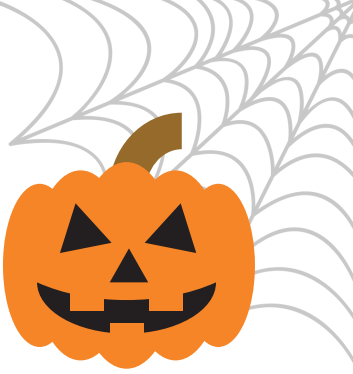

6 Count and add. Write the answer in each box.

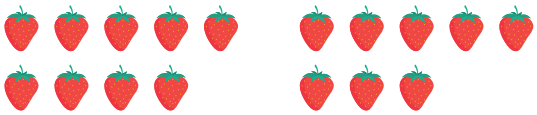

☐ + ☐ = ☐

7 Tick (✓) the correct time shown on each clock.

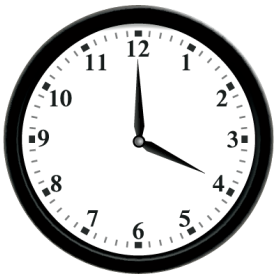

2 o'clock	
3 o'clock	
4 o'clock	

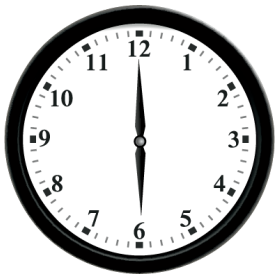

5 o'clock	
6 o'clock	
7 o'clock	

8 Solve the word problem below.

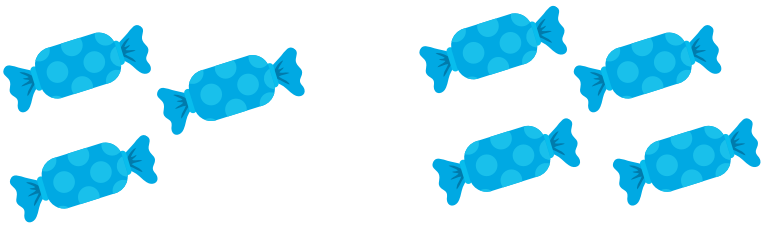

☐ + ☐

Benny has 3 pieces of candy. He bought 4 more pieces.

How many pieces of candy does Benny have altogether?

Benny has _____ pieces of candy altogether.

Gamified Learning

Research Proven Curriculum

Personalized Progress Reports

Spark Education
www.sparkedu.com

Try a FREE class

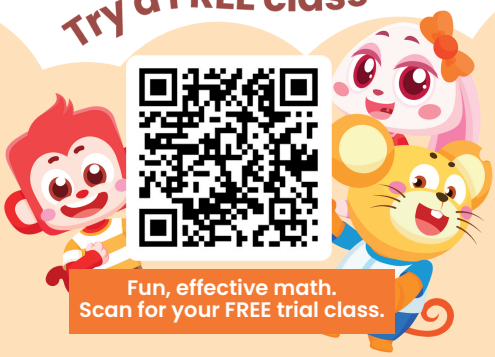